Describe the Groups

To describe equal groups.

Complete the sentences to describe the groups.

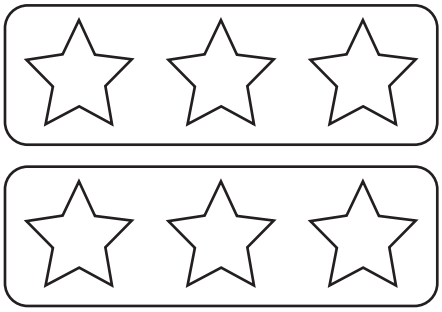

There are _____ equal groups.

There are _____ stars in each group.

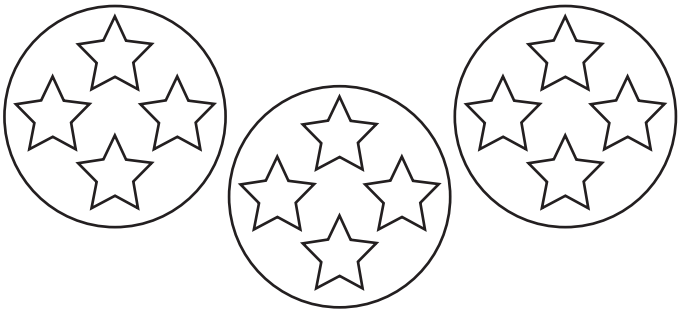

There are _____ equal groups.

There are _____ stars in each group.

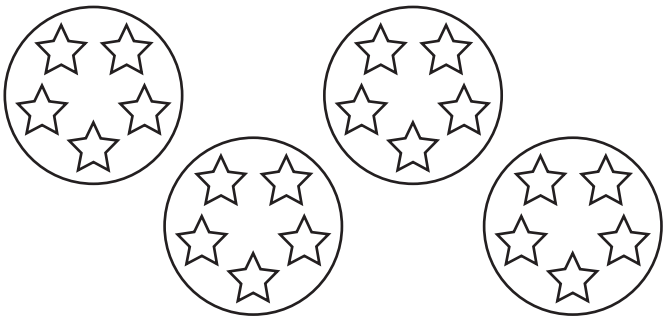

There are _____ groups of _____.

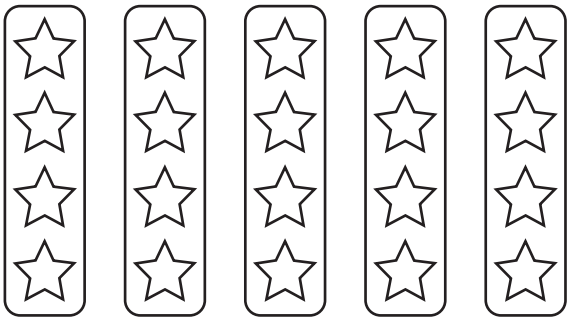

There are _____ groups of _____.

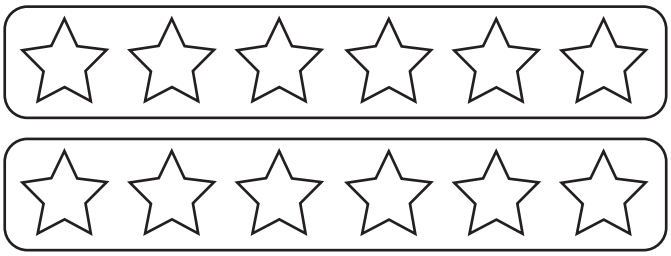

There are _____ groups of _____.

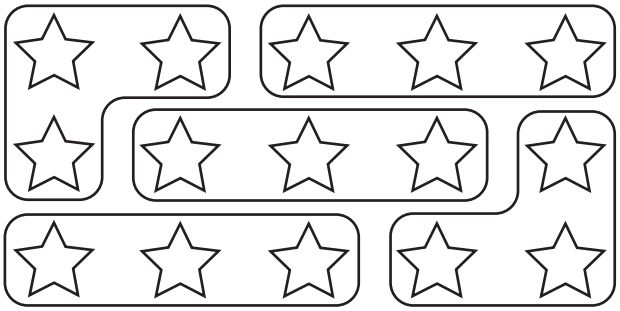

There are _____ groups of _____.

twinkl Quality Standard Approved