# Adding and subtracting fractions

MyMaths

## Question 1

Can you complete these adding and subtracting fractions calculations?

**a** $\frac{2}{5} + \frac{1}{5} = \frac{\square}{\square}$

**b** $\frac{7}{8} - \frac{4}{8} = \frac{\square}{\square}$

**c** $\frac{3}{4} - \frac{1}{4} = \frac{\square}{\square}$

**d** $\frac{3}{11} + \frac{5}{11} = \frac{\square}{\square}$

## Question 2

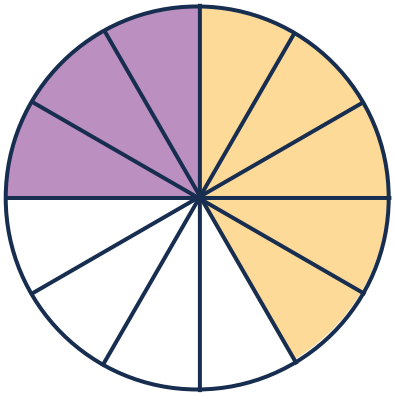

**a** Can you write an addition sentence for this diagram?

$\frac{\square}{\square} + \frac{\square}{\square} = \frac{\square}{\square}$

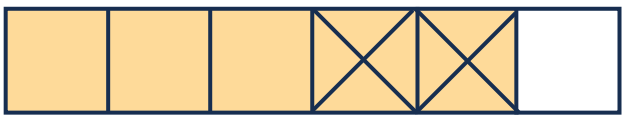

**b** Can you write a subtraction sentence for this diagram?

$\frac{\square}{\square} - \frac{\square}{\square} = \frac{\square}{\square}$



For further practice, log in to **mymaths.co.uk** to access our WR Summer term booster pack

OXFORD

# Adding and subtracting fractions

MyMaths

**c** Can you draw a diagram for this addition sentence?

$$\frac{2}{9} + \frac{5}{9} = \frac{\square}{\square}$$

## Question 3

Can you complete the missing parts of these calculations?

**a** $\frac{1}{5} + \frac{\square}{5} = \frac{5}{5} - \frac{\square}{5}$

**b** $\frac{\square}{12} - \frac{\square}{12} = \frac{3}{12} + \frac{\square}{\square}$

**c** $\frac{9}{10} = \frac{\square}{10} + \frac{\square}{10}$

**d** $\frac{\square}{6} + \frac{3}{6} = \frac{\square}{6} + \frac{\square}{6}$

## Question 4

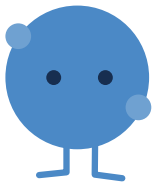

Theo has $\frac{7}{8}$ of a tin of paint. He uses $\frac{5}{8}$ of the tin to paint his front door. How much paint does he have left?

$$\frac{\square}{\square}$$



For further practice, log in to **mymaths.co.uk** to access our WR Summer term booster pack

OXFORD