Junkyard

Activity Sheet

EducationCity.com

Name: _____ Class: _____

There are three properties next to each item below. Draw a circle around the correct property for the item. One has been done for you.

1	raincoat 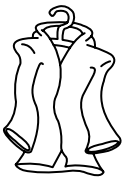	**waterproof** permeable rigid
2	cuddly toy 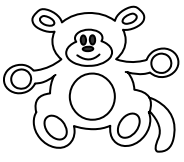	magnetic soft transparent
3	brick 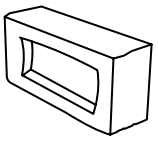	soft flexible opaque
4	paper envelope 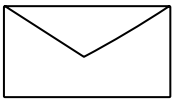	waterproof flexible hard
5	wooden table 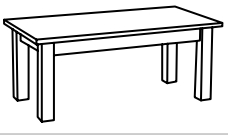	soft magnetic rigid
6	window 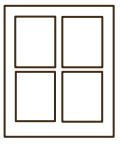	transparent opaque permeable
7	stone 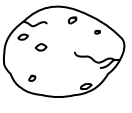	soft flexible hard
8	steel knife 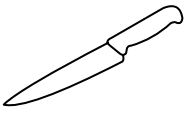	non-magnetic magnetic soft
9	plastic bucket 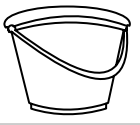	magnetic permeable non-magnetic
10	woolly jumper 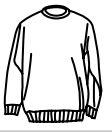	permeable waterproof magnetic
11	rubber duck 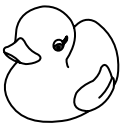	magnetic permeable waterproof

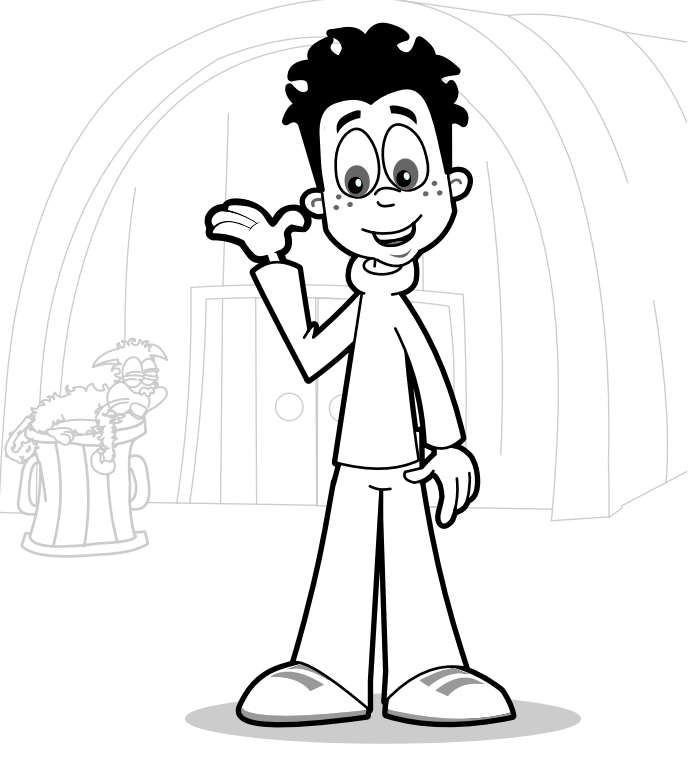

© EducationCity.com

This may be reproduced for class use within current subscriber institutions.